Q1.

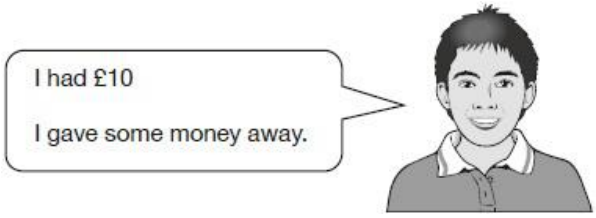

Dev says,

Which expression shows how much money Dev has left?

Tick **one**.

a is the amount of money, in pounds, that Dev gave away.

$10 + a$ ☐

$10 \div a$ ☐

$a - 10$ ☐

$10 - a$ ☐

$a \times 10$ ☐

Q2.

$n = 22$

What is $2n + 9$?

☐

$2q + 4 = 100$

Work out the value of q.

$q =$ ☐

Q3.

The numbers in this sequence **increase** by 45 each time.

Write the missing numbers.

☐ 155 200 245 ☐ ☐

Q4.

In this sequence, the rule to get the next number is

Multiply by 2, and then add 3

Write the missing numbers.

	25	53	

Q5.

A theme park sells tickets online.

Each ticket costs £24

There is a £3 charge for buying tickets.

Which of these shows how to calculate the total cost, in pounds?

Tick **one**.

number of tickets × 3 + 24 ☐

number of tickets × 24 + 3 ☐

number of tickets + 3 × 24 ☐

number of tickets + 24 × 3 ☐

Q6.

Substitute the following to work out the values of the expressions.

$w = 3 \quad x = 5 \quad y = 2.5$

- $w + 10$
- $w + x$
- $y - w$