Introducing the 3 Times Table: Counting in 3s

Each alien has 3 eyes. How many eyes are on each set of aliens below?

_____ eyes

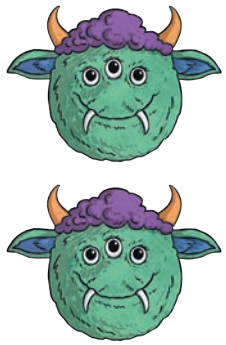

_____ eyes

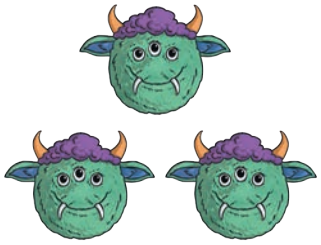

_____ eyes

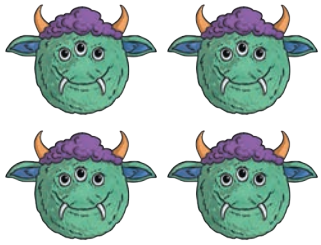

_____ eyes

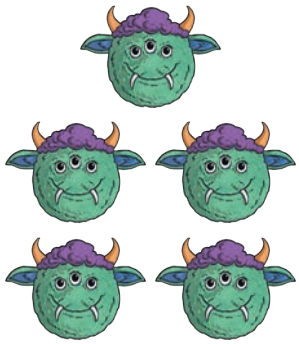

_____ eyes

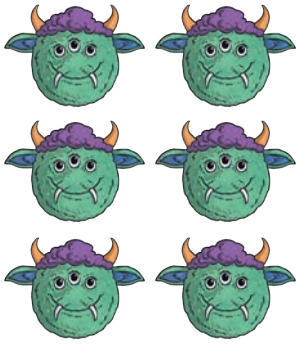

_____ eyes

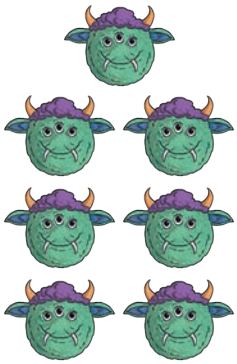

_____ eyes

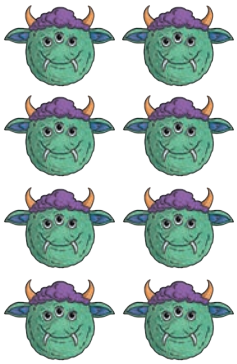

_____ eyes

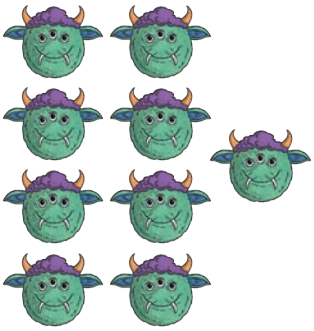

_____ eyes

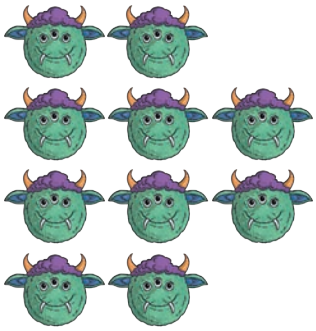

_____ eyes

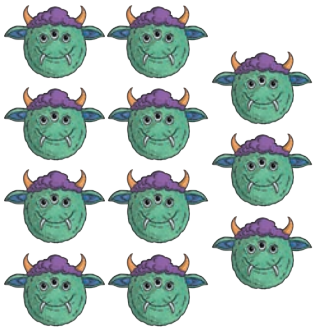

_____ eyes

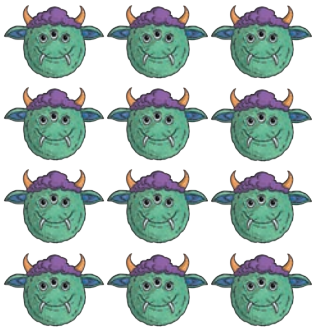

Introducing the 3 Times Table: Counting in 3s

Count in 3s

_____ _____ _____ _____ _____ _____ _____ _____ _____ _____ _____ _____

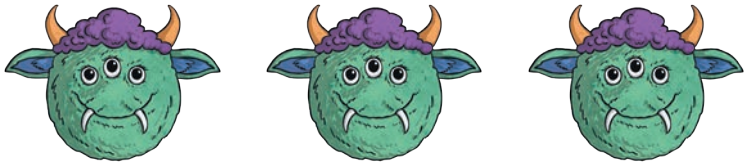

There are 3 eyes on each alien. How many eyes are on 3 aliens?

_____ **eyes**

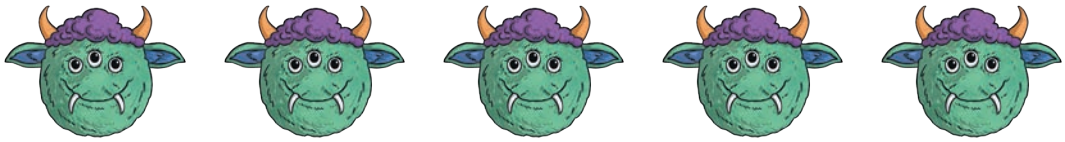

There are 3 eyes on each alien. How many eyes are on 5 aliens?

_____ **eyes**

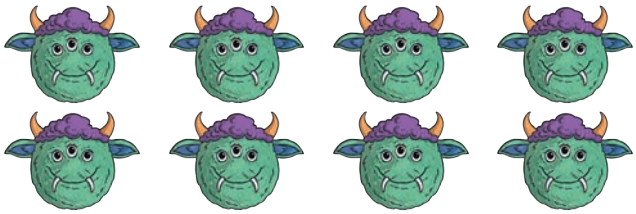

There are 3 eyes on each alien. How many eyes are on 8 aliens?

_____ **eyes**

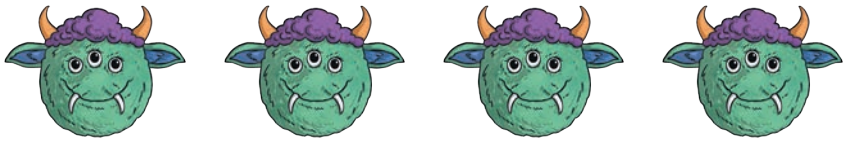

There are 3 eyes on each alien. How many eyes are on 4 aliens?

_____ **eyes**

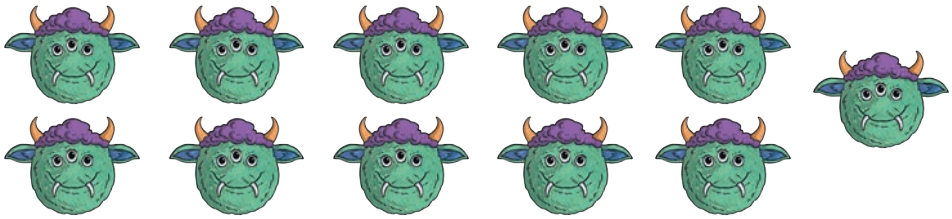

There are 3 eyes on each alien. How many eyes are on 11 aliens?

_____ **eyes**

Introducing the 3 Times Table: Counting in 3s

Count in 3s

_____ _____ _____ _____ _____ _____ _____ _____ _____ _____ _____ _____

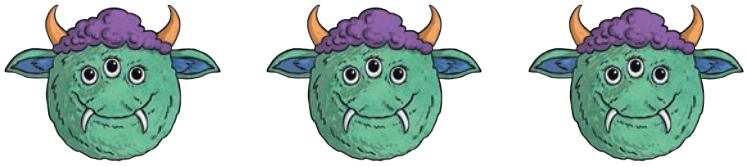

There are 3 eyes on each alien. How many eyes are on 3 aliens?

_____ aliens have _____ eyes altogether.

How many eyes are on 5 aliens? Draw the aliens below.

_____ aliens have _____ eyes altogether.

How many eyes are on 8 aliens? Draw the aliens below.

_____ aliens have _____ eyes altogether.

Introducing the 3 Times Table: Counting in 3s

How many eyes are on 4 aliens? Draw the aliens below.

_____ aliens have _____ eyes altogether.

How many eyes are on 11 aliens? Draw the aliens below.

_____ aliens have _____ eyes altogether.

Challenge

There are 12 eyes altogether. How many aliens are there?
Draw them below.

Introducing the 3 Times Table: Counting in 3s **Answers**

Each alien has 3 eyes. How many eyes are on each set of aliens below?

6 eyes

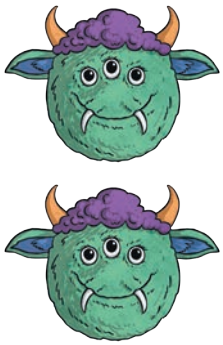

9 eyes

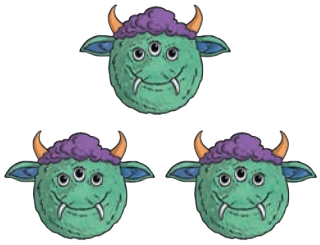

12 eyes

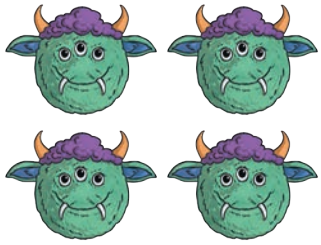

15 eyes

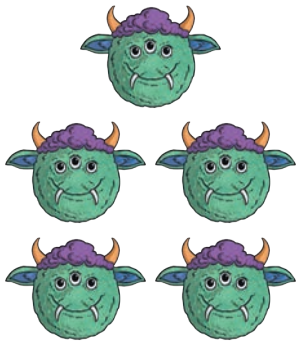

18 eyes

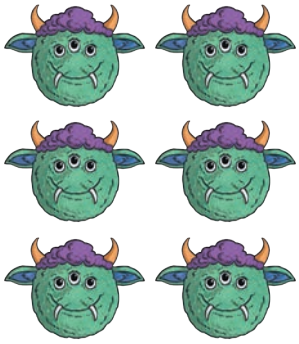

21 eyes

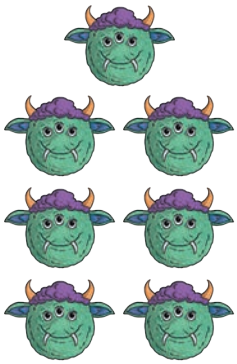

24 eyes

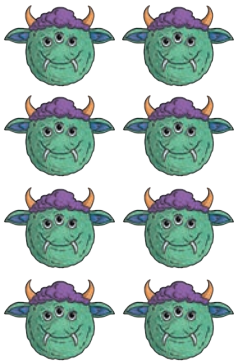

27 eyes

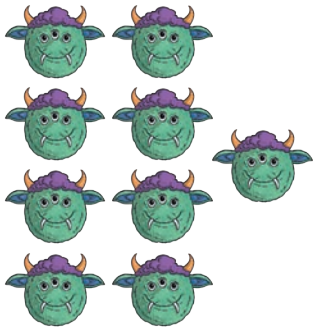

30 eyes

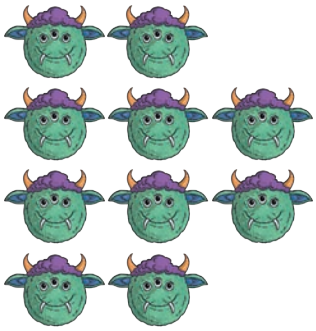

33 eyes

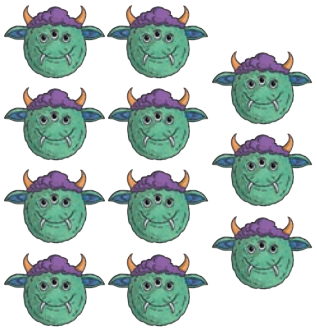

36 eyes

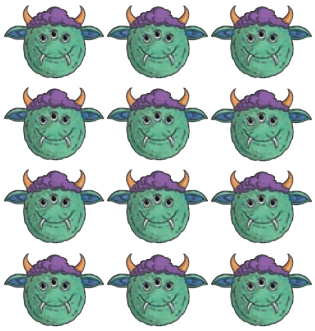

Introducing the 3 Times Table: Counting in 3s **Answers**

Count in 3s

3 6 9 12 15 18 21 24 27 30 33 36

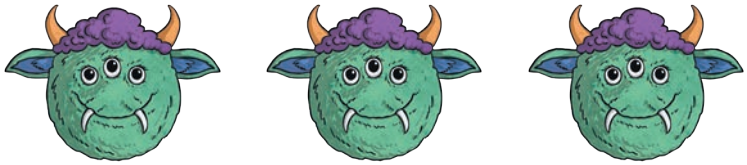

There are 3 eyes on each alien. How many eyes are on 3 aliens?

9 eyes

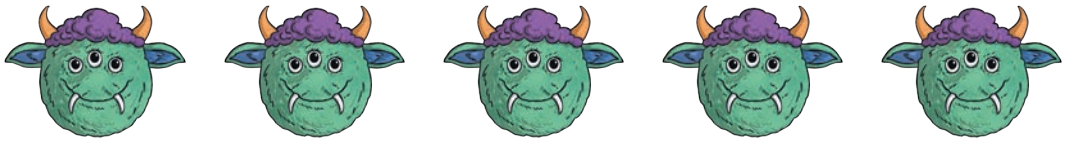

There are 3 eyes on each alien. How many eyes are on 5 aliens?

15 eyes

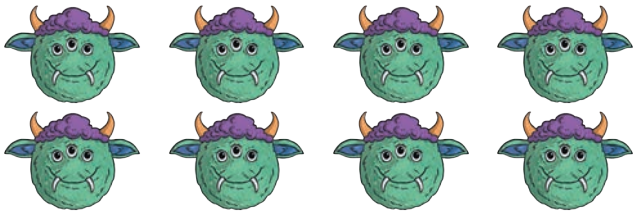

There are 3 eyes on each alien. How many eyes are on 8 aliens?

24 eyes

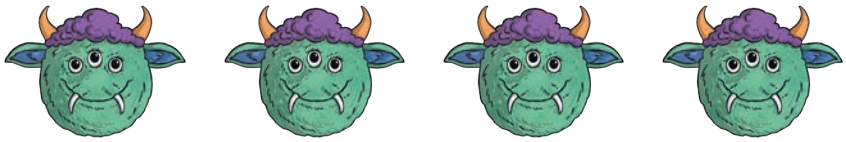

There are 3 eyes on each alien. How many eyes are on 4 aliens?

12 eyes

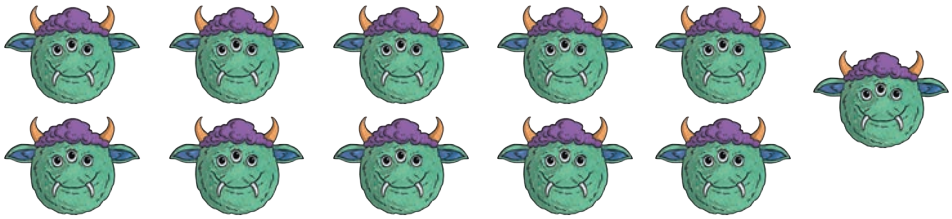

There are 3 eyes on each alien. How many eyes are on 11 aliens?

33 eyes

Introducing the 3 Times Table: Counting in 3s **Answers**

Count in 3s

3 6 9 12 15 18 21 24 27 30 33 36

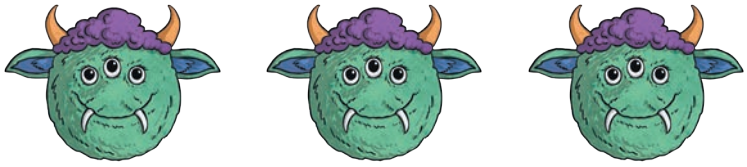

There are 3 eyes on each alien. How many eyes are on 3 aliens?

3 aliens have **9** eyes altogether.

How many eyes are on 5 aliens? Draw the aliens below.

5 aliens have **15** eyes altogether.

How many eyes are on 8 aliens? Draw the aliens below.

8 aliens have **24** eyes altogether.

Introducing the 3 Times Table: Counting in 3s **Answers**

How many eyes are on 4 aliens? Draw the aliens below.

4 aliens have **12** eyes altogether.

How many eyes are on 11 aliens? Draw the aliens below.

11 aliens have **33** eyes altogether.

Challenge
There are 12 eyes altogether. How many aliens are there?
Draw them below.

There are 4 aliens.